Homework 2 Solution

SPECIAL NOTICE: for binary search tree (including AVL and B-tree) insertion and deletion operations, the following answers are only recommended. The answers may not be unique since there are many ways to finish the operations, e.g. deleting an element in a binary search tree is not unique. Different books could also describe different algorithms for these operations. However, the basic idea remains the same.

3.2 (2);

$$(((9-2)+3)*(7-1))$$

$$60$$

3.3 (2);

$$(4-((5*6)/(7+8)))$$

$$2$$

3.5;

Advantage: dynamically change the size of the stack; no need to pre-assign the memory for the stack

Disadvantage: additional space is needed to store the pointers; implementation is more complicated than the continuous array based implementation

3.9;

Prefix: -**ab+cde

Infix: (((a*b)*(c+d))-e)

Postfix: ab*cd+*e-

3.10;

(1)

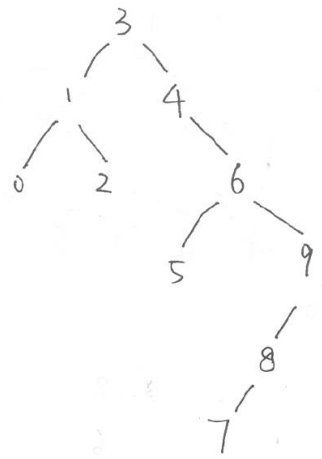

after insertion, the tree is :

(2)

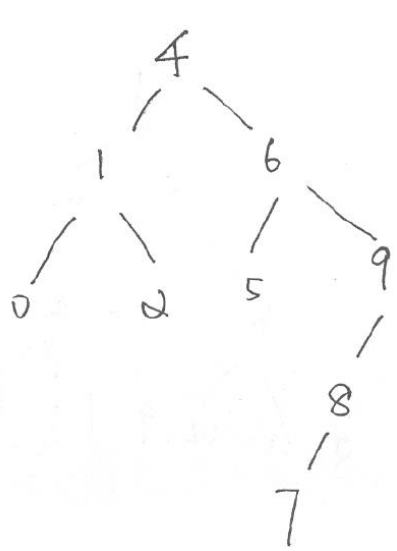

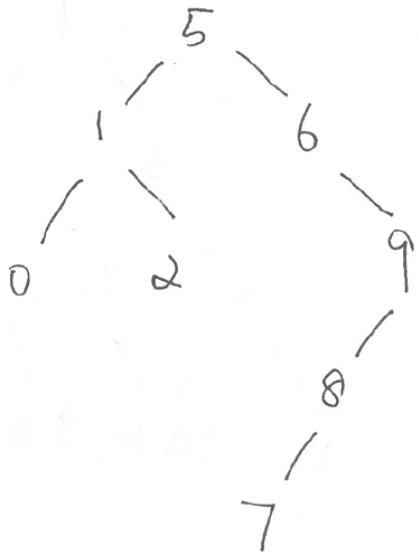

after deleting the root twice, the trees are:

3.11;

(1)

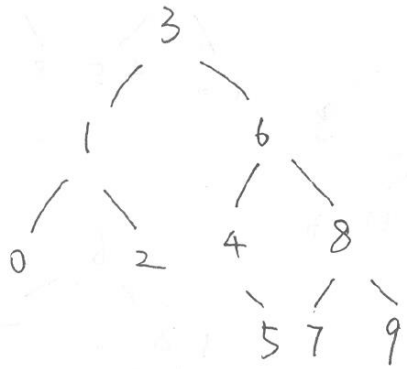

after insertion, the AVL tree is :

(2)

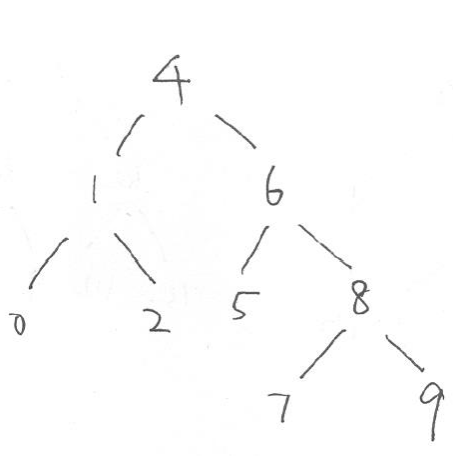

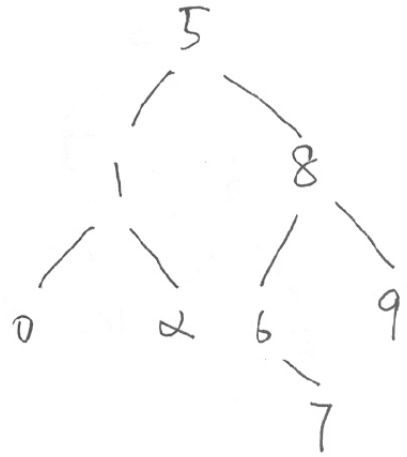

after deleting the root twice, the trees are:

3.12 (2);

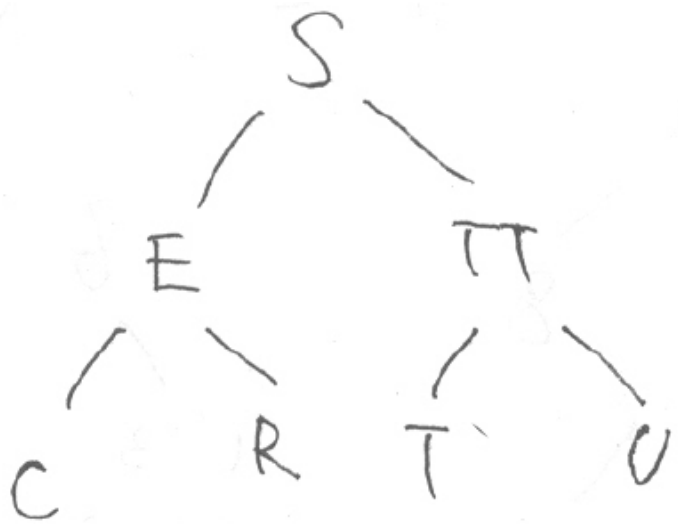

3.18;

(1)

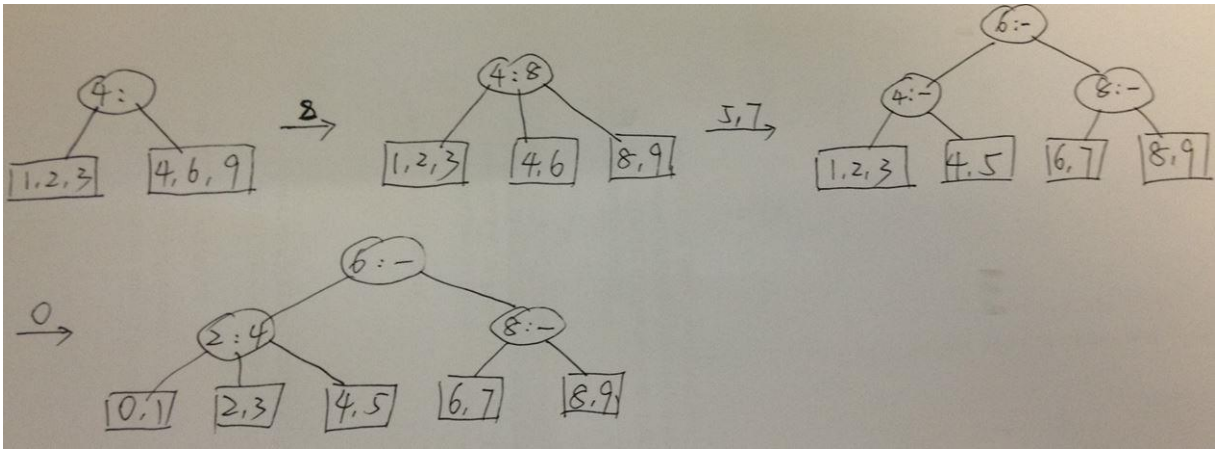

after insertion, the 2-3 tree is:

(2)

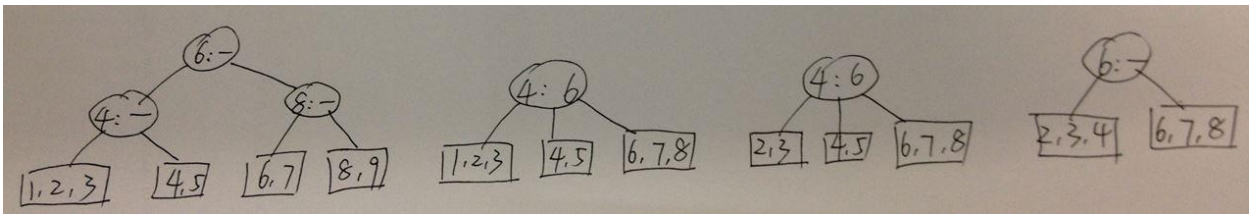

after deleting 0, 9, 1 and 5, the tree are as follows:

4.1 (1) and (2);

open hash table:

0			
1	4371		
2			
3	1323	6173	
4	4344		
5			
6			
7			
8			
9	4199	9679	1989

closed hash table:

0	9679
1	4371
2	1989
3	1323
4	6173
5	4344
6	
7	
8	
9	4199

4.4;

(1) True

(2) False

(3) 3000,007 bits

(4)(5) The problem is not clearly defined.

4.15;

$$1 + 2 + \cdots + N = O(N^2)$$

5.1;

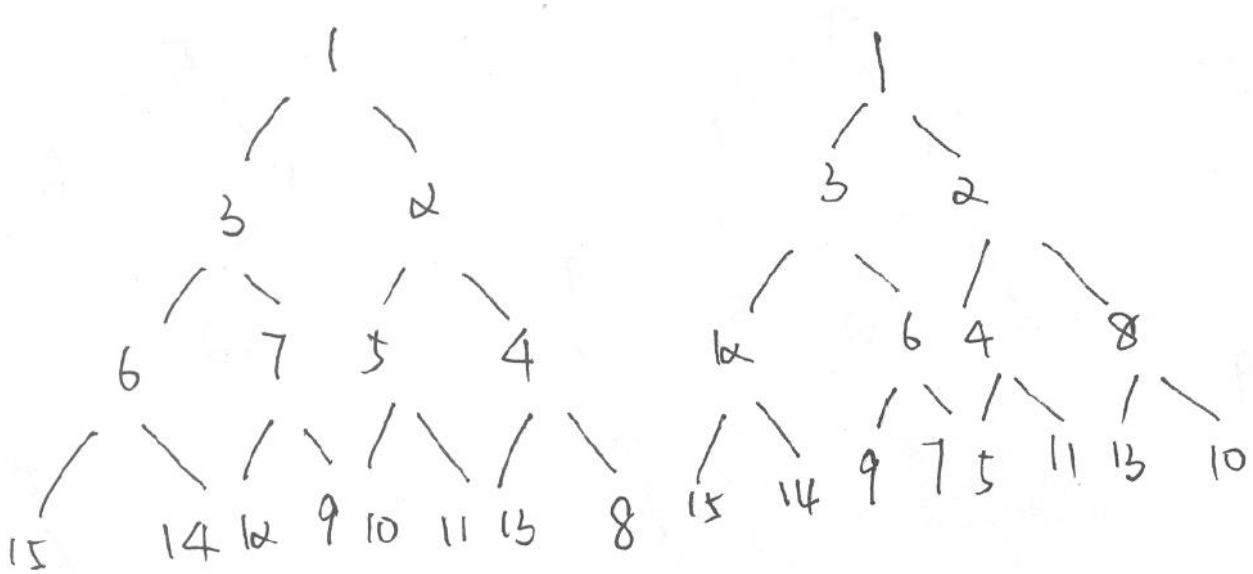

The built trees are as follows, corresponding to (1) and (2):

5.2;

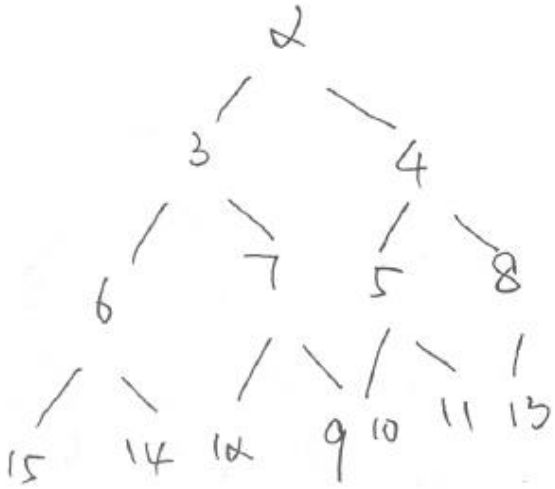

After deleting the minimal value for the above heaps three times, the heaps are listed in the following.

The left is for 5.1 (1); while the right is for 5.1(2).

2
3
4
6
7
5
8
15
14
12
9
10
11
13

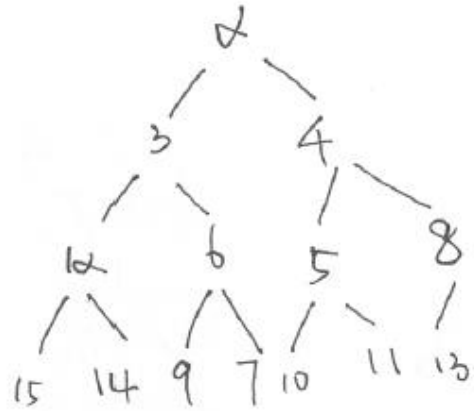
2
3
4
12
6
5
8
15
14
9
7
10
11
13

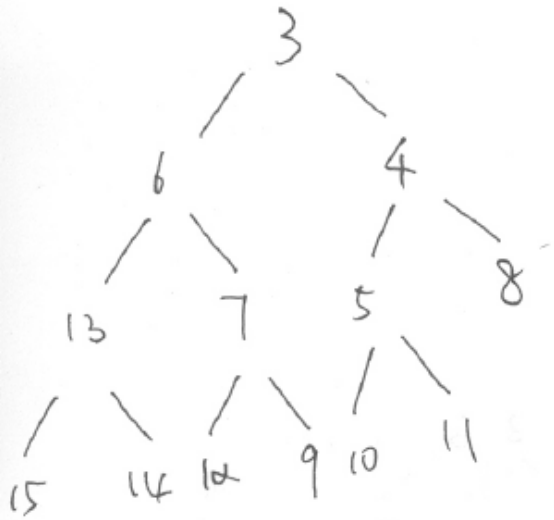
3
6
4
13
7
5
8
15
14
12
9
10
11

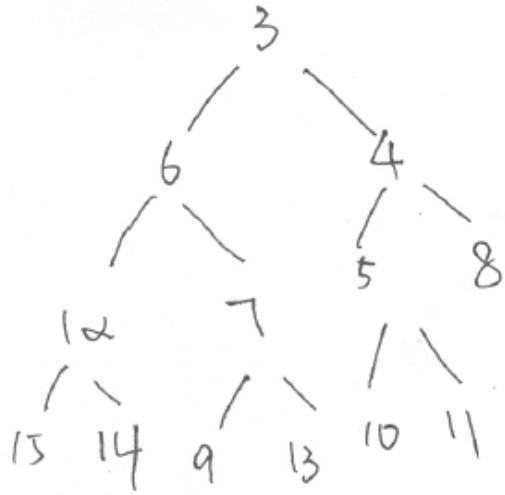
3
6
4
5
8
12
7
15
14
9
13
10
11

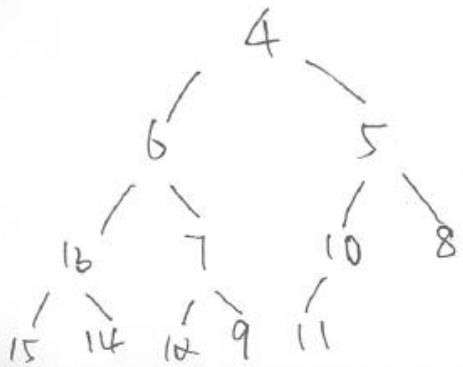
4
6
5
13
7
10
8
15
14
12
9
11

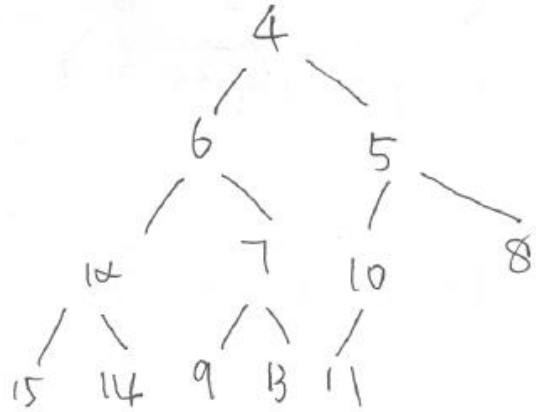
4
6
5
12
7
10
8
15
14
9
13
11